NEHA PUBLIC SCHOOL

130/557 B BAKAR GANJ. KANPUR

HOLIDAY HOMEWORK

Session : 2024-25

CLASS

7th (ENG. MED.)

PASTE

YOUR

PHOTO

NAME : .....

LeaRniNG is fun!

LEARN LITERARY HOMEWORK

English Litt.– Lesson- 1, 2, 3 All Exercises.

English Lang.– Lesson- 1, 2 All Exercises.

Hindi Litt.– पाठ 1 से 3 तक पूरा अभ्यास कार्य।

Hindi Lang.– पाठ 1, 2 तक पूरा अभ्यास कार्य।

Maths – Unit- 1, 2 All Excercises. Table 2 to 20.

Science– Lesson 1 , 2 All Exercises.

Project Work- Make any one diagram on full size chart paper-
1- Computer System 2- Photosynthesis

English is FUN!

1- Answer of the following questions-

a)- Where is the little plant in?

b)- What did Bhima ask the old monkey to do?

c)- Write the definition of Subject & Predicate?

d)- Write the definition of Assertive Sentence?

2- Write the meaning-

Buried, Proud, Rudley, Sunny, Bloom

3- Write the kinds of the following sentences-

a)- Hunter shot an arrow into the air. = ...

b)- The cackling of geese saved Rome. = ...

c)- What a horrible sight it was! = ...

d)- Can we help them? = ...

4-

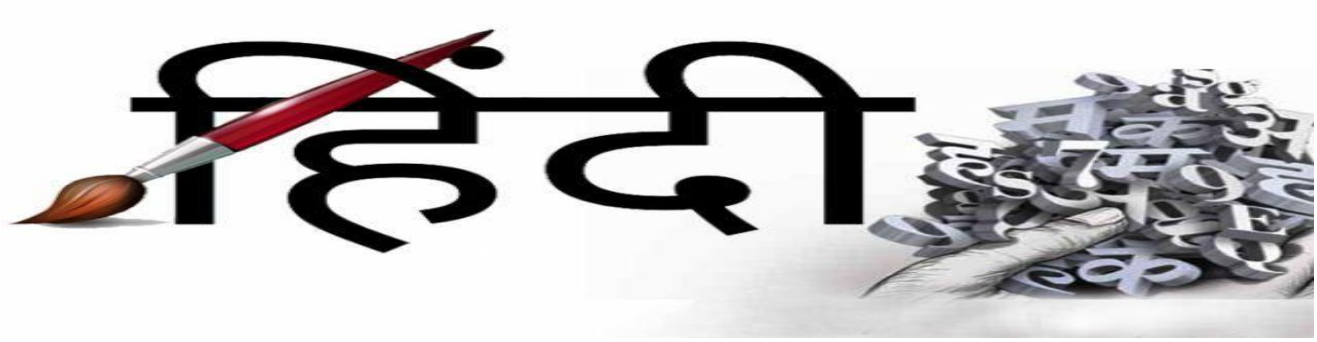

Translate into English-

a)- लक्ष्मण राम के छोटे भाई थे।

b)- भीम बहुत घमंडी था।

c)- भीम अर्जुन का भाई था।

d)- भीम के पिता का नाम राजा पांडु था।

1- निम्न् प्रश्नों के उत्तर दो-

a)- एकता से रहने का क्या लाभ है ?

b)- लोगो ने कानून और धर्म में अंतर किस प्रकार कर दिया है ?

c)- बोली किसे कहते है ? उदाहरण सहित लिखिए ?

d)- स्पर्श व्वयंजन किसे कहते है ? इनकी संख्या लिखिए ?

2- निम्न् के शब्दार्थ लिखो-

भस्म, मनीषी, आस्था, एकटक, चौसिंगा

3- निम्न् शब्दों को अपने वाक्यो में प्रयोग कीजिए–

a)- मूर्खता – .....

b)- मजाक – .....

c)- प्रतिष्ठा – .....

d)- भयभीत – .....

4-

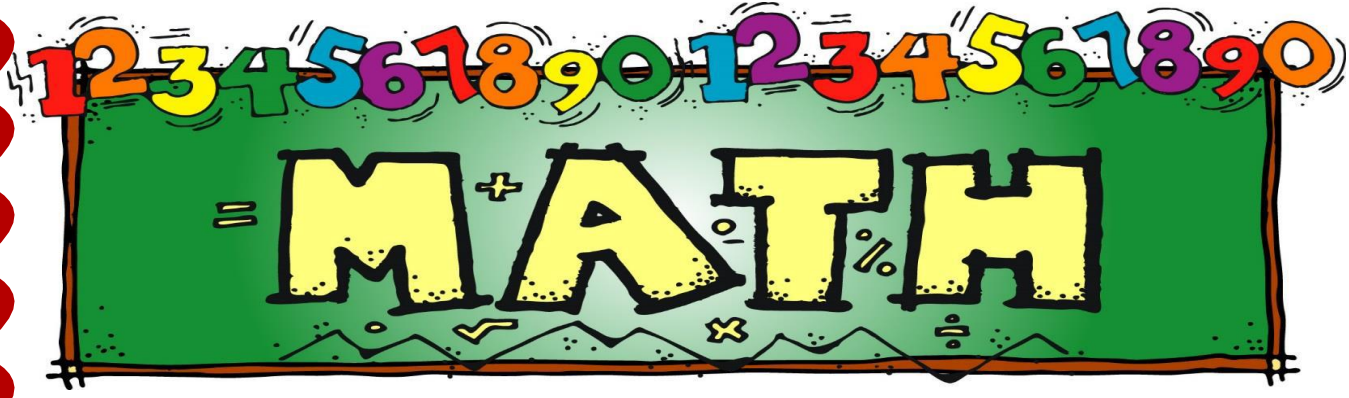

सुमेल कीजिए–

राजभाषा	रोमन
गुरुमुखी	फारसी
बोली	हिंदी
अंग्रेजी	लिपि
उर्दू	भोजपुरी

1- Solve the following-

a)- Write down a pair of integers whose sum is -7

b)- Find the products- i- $3 \times (-1)$ ii- $(-3)\times(-6)\times(-2)\times(-1)$

c)- Verify the following- $18 \times [7 + (-3)] = [18 \times 7] + [18 \times -7]$

2- Solve the following-

a)- Evaluate the following- i- $(-30) \div 10$ ii- $[(-6) + 5] \div [(-2)+1]$

b)- Fill in the blanks- i- $(-75) \div$____ $= -1$ ii- ____$\div(4) = -3$

c)- The temperature at 12 noon was 10^0 C above zero. If it decreases at the rate of 2^0 C per hour until midnight, at what time would the temperature by 8 C below zero? What would be the temperature at mid-night?

3-

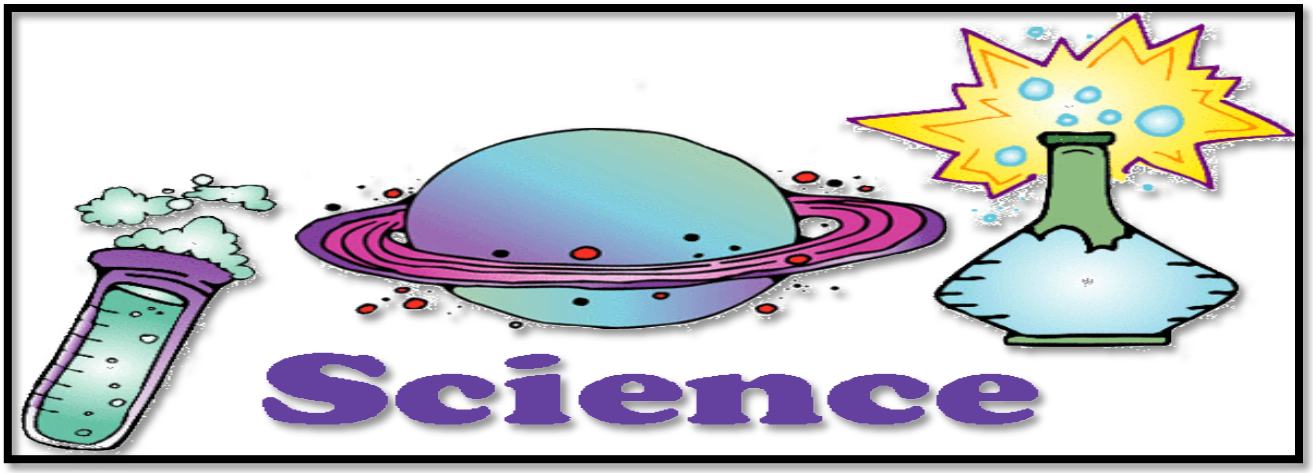

Solve the following-

a)- Compare the following- i- 3/4 and 4/5 ii- 3/5 and 5/7

b)- Find the sums- i- 3/5 + 2/15 + 7/10 ii- 5/6 + 3/4 + 4

c)- Find the product- i- $4 \times 3/7$ ii- $15/32 \times 24$

1- Answer of the following questions-

a)- What is photosynthesis?

b)- What is symbiosis?

c)- What is digestion?

d)- How does hydra capture its food?

2- Fill in the blanks-

a)- …….. fixes nitrogen for leguminous plants.

b)- Bladderwort is an example of ……. plants.

c)- Tentacles are found in …….

d)- Teeth are covered with a white hard coating called ……..

3- Match the following-

Food Pipe	Ingestion
Small intestine	Ruminants
Chewing of cud	Anus
Intake of food	Absorption
Egestion	Oesophagus

4-

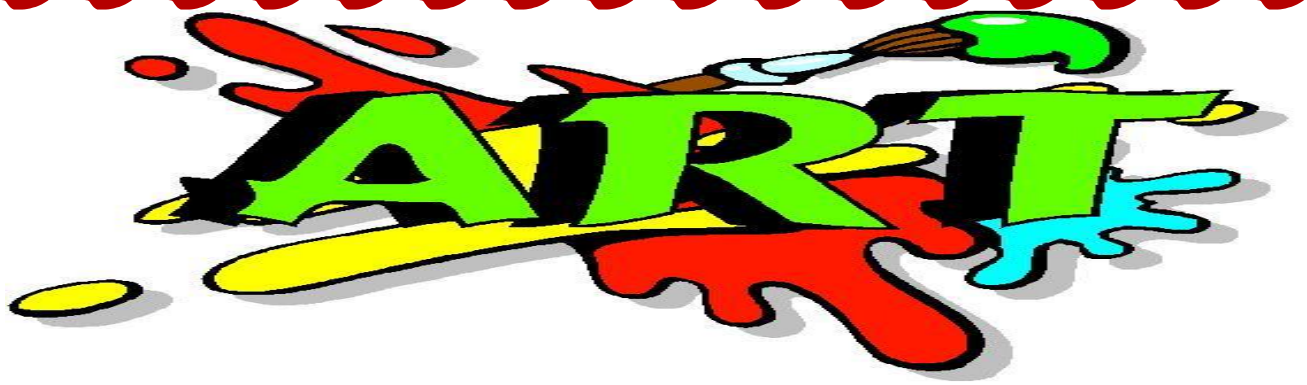

Draw the figure of ‘Mushroom’-

KindergartenWorksheets.net

www.kindergartenworksheets.net

Free Math Coloring Worksheet

Making 10

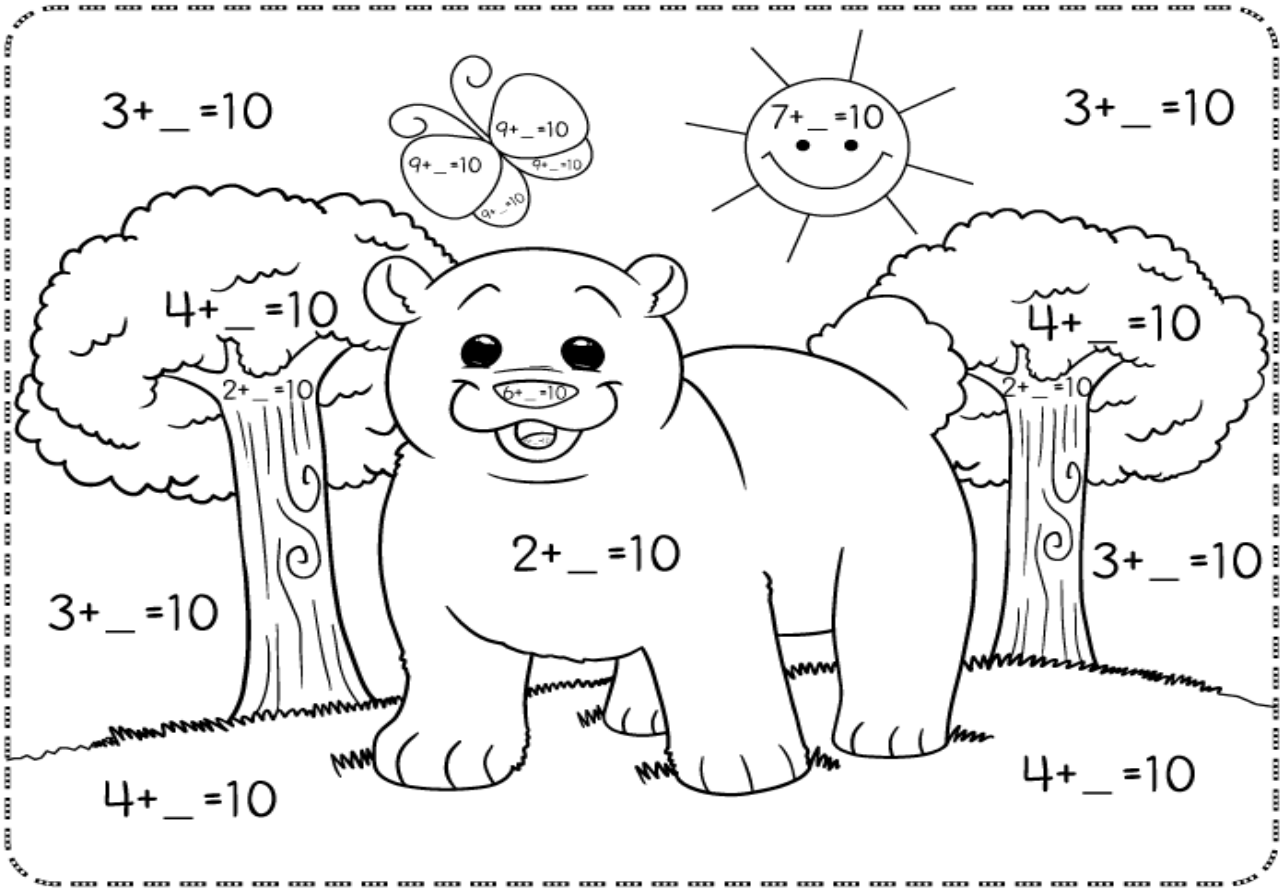

Name_____

8	brown	6	green	3	red
1	yellow	7	blue	4	pink

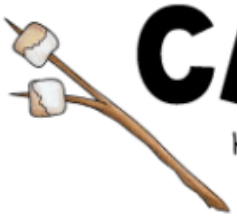

CAMPING

KINDERGARTEN WORD SEARCH

L	W	T	C	A	N	B	R
H	F	I	R	E	P	U	Y
A	J	C	O	D	A	G	T
T	B	A	G	X	N	S	E
D	Z	M	T	R	E	E	N
M	A	P	I	O	H	K	T

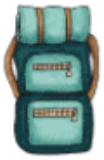

BAG

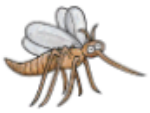

BUGS

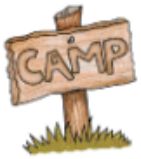

CAMP

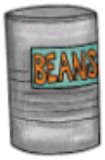

CAN

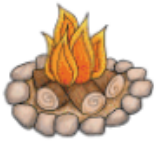

FIRE

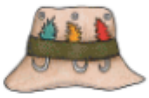

HAT

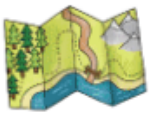

MAP

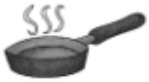

PAN

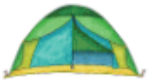

TENT

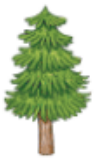

TREE

COLOUR THE GIVEN PICTURE AND SPOT THE 10 DIFFRENCES AND MAKE CIRCLE

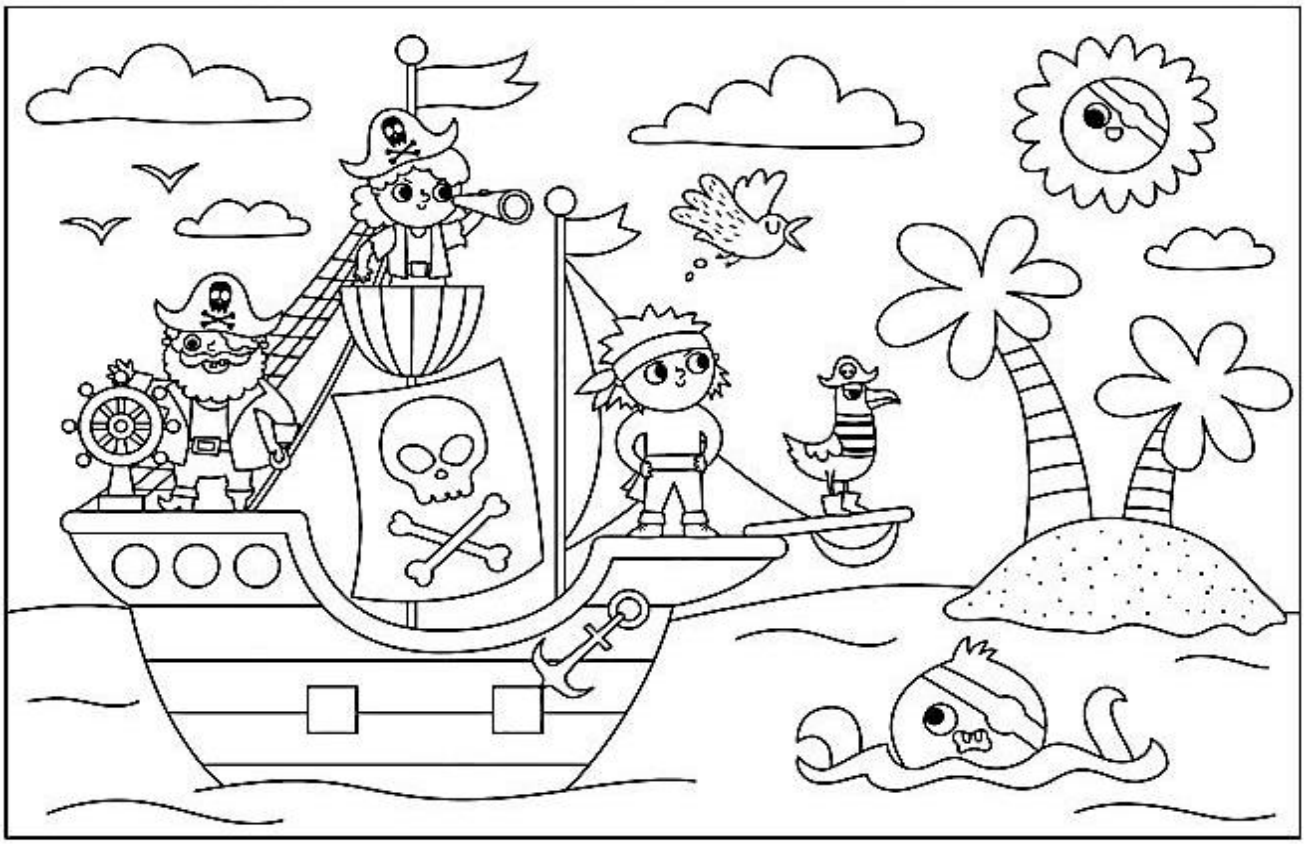

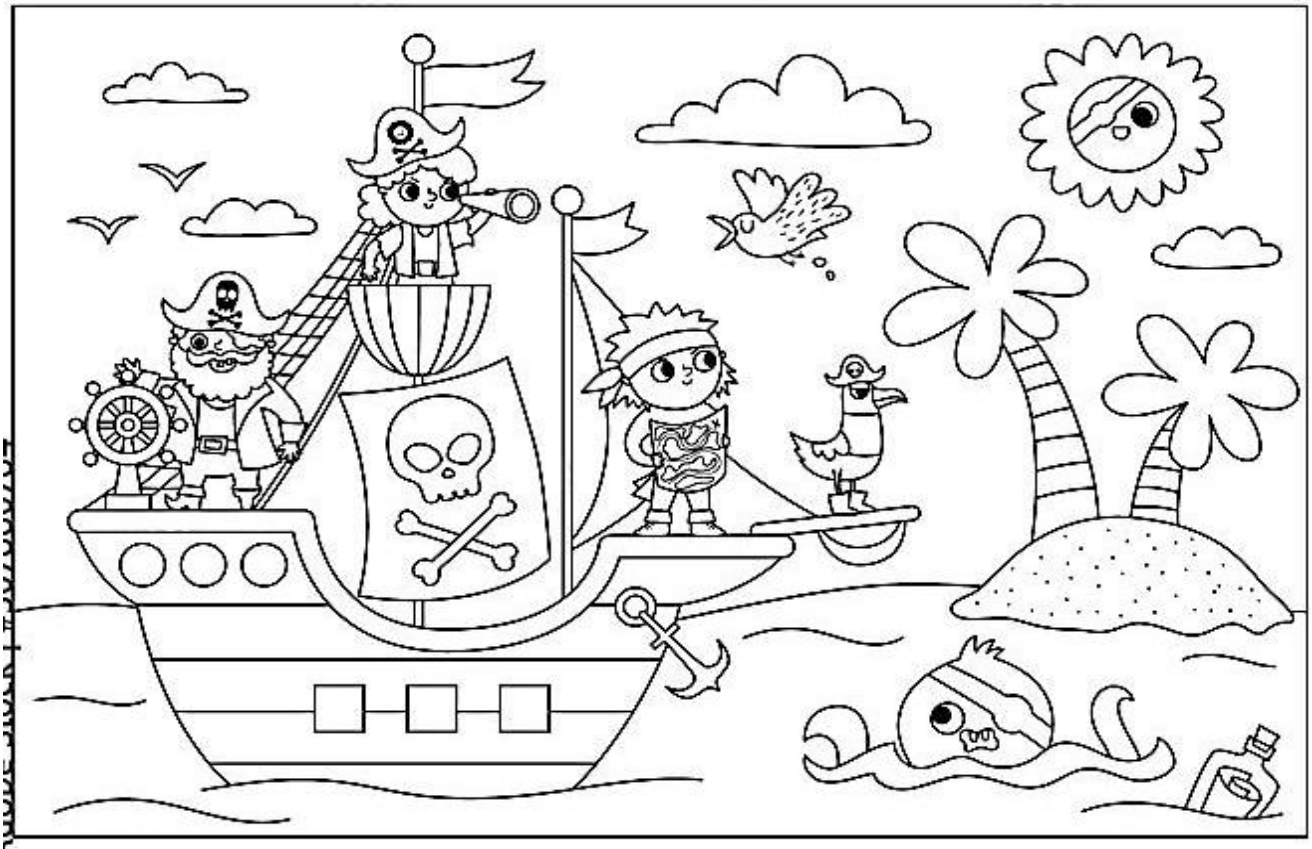

PLANT A TREE ACTIVITY WITH PARENTS

1. Plant a small tree in a pot or a ground near your home and observe the growth of plant daily.
   अपने घर में एक गमले में या आस–पास ज़मीन में एक छोटा पेड़ लगाइए और प्रतिदिन पौधे की वृद्धि का निरीक्षण करें।)
2. Click pictures of the plant daily and paste here.
   पौधे की रोज़ाना फोटो खींचें और यहाँ चिपकाएँ।

MAKE A NEST ACTIVITY WITH PARENTS

1. Make a nest on the rooftop of your house and keep some food and water for birds.
   अपने घर की छत पर एक घोंसला बनाएँ और चिड़िया के लिए दाने और पानी रखें।
2. Daily observe the nest and click pictures of the nest with bird and paste here.
   प्रतिदिन घोंसले का निरीक्षण करें और चिड़िया के साथ फोटो खींचकर यहाँ चिपकाएँ।

ABOUT JOURNEY WITH FAMILY

1. Visit a new place during summer holidays with your parents.
   गर्मी की छुट्टी में अपने माता–पिता के साथ कहीं घूमने जाएँ।
2. Click pictures of the places you visit and paste here.
   जहाँ–जहाँ आप घूमें वहाँ की अपनी फोटो खींचें और यहाँ चिपकाएँ।

COTTON PASTING ACTIVITY

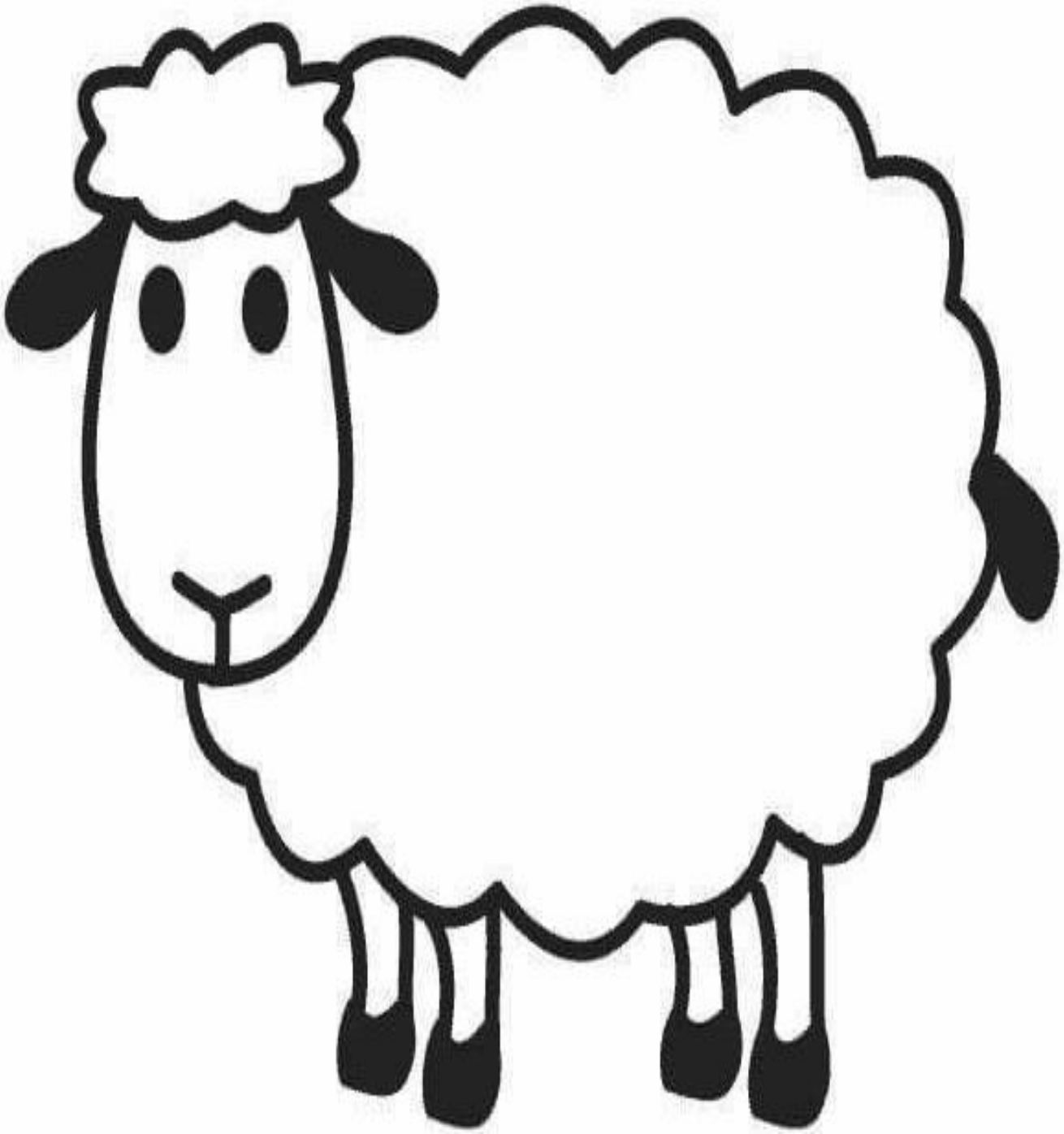

Instructions –Let's paste cotton in the sheep.

Objective -To enhance fine motor skills of the child.

IMPORTANT POINTS:

- School Will Re-Open On 1st July 2024 As Per Summer Timings Of The School.

  SCHOOL TIMING:- (ENGLISH MEDIUM)

  PG. TO U.K.G. CLASS – 12:00 PM TO 4:30 PM

  1 TO 12 CLASS – 7:30 AM TO 12:00 PM

- Let The Little One Do All The Homework Under Your Supervision.
- Kindly Submit The Holiday Homework On The Re-Opening Day Of The School.

We Hope You Will Enjoy These Activities And Come Back To School With A New Zeal And Enthusiasm.

HAVE A HAPPY & CHEERFUL VACATION!

MR. C.A. ANSARI MANAGER	MR. SHAHNAWAZ ANSARI PRINCIPAL(J.H.)	MR. ISHAN ANSARI PRINCIPAL(PRIMARY)

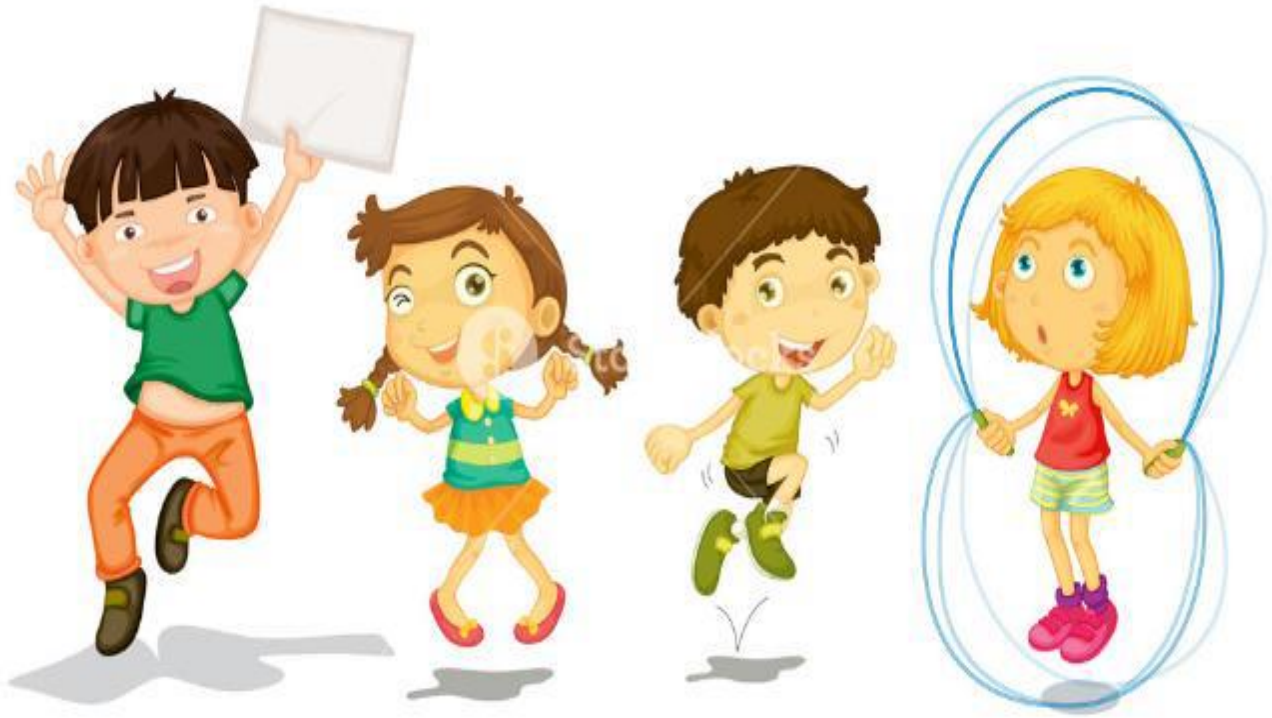